Cambridge O Level

Cambridge International Examinations
Cambridge Ordinary Level

GEOGRAPHY **2217/23**

Paper 2 **October/November 2014**

INSERT

2 hours 15 minutes

3910867506-I

READ THESE INSTRUCTIONS FIRST

This Insert contains Photograph A for Question 4, Figs 10 and 12, Photograph B and Tables 1 and 2 for Question 7, and Fig. 14 for Question 8.

The Insert is **not** required by the Examiner.

This document consists of **5** printed pages and **3** blank pages.

DC (NH/JG) 81429/2
© UCLES 2014

CAMBRIDGE International Examinations

https://xtremepape.rs/

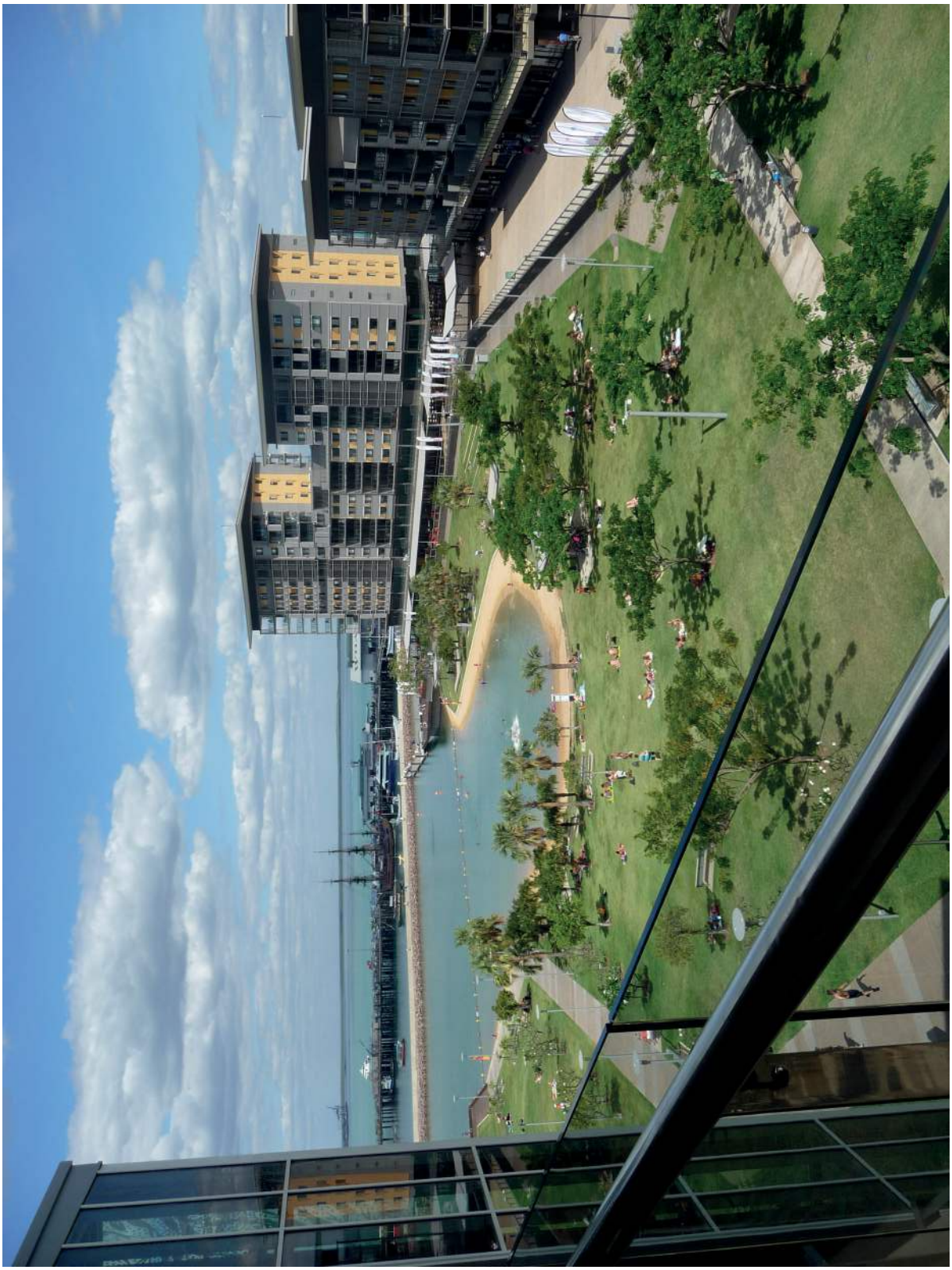

Photograph A for Question 4

https://xtremepape.rs/

Fig. 10 for Question 7

Diagram of velocity meter (flow meter)

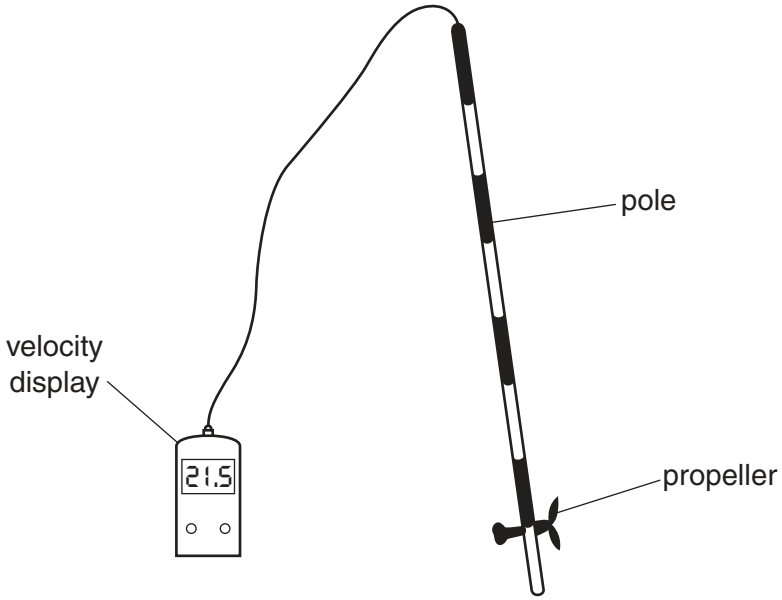

Photograph B for Question 7

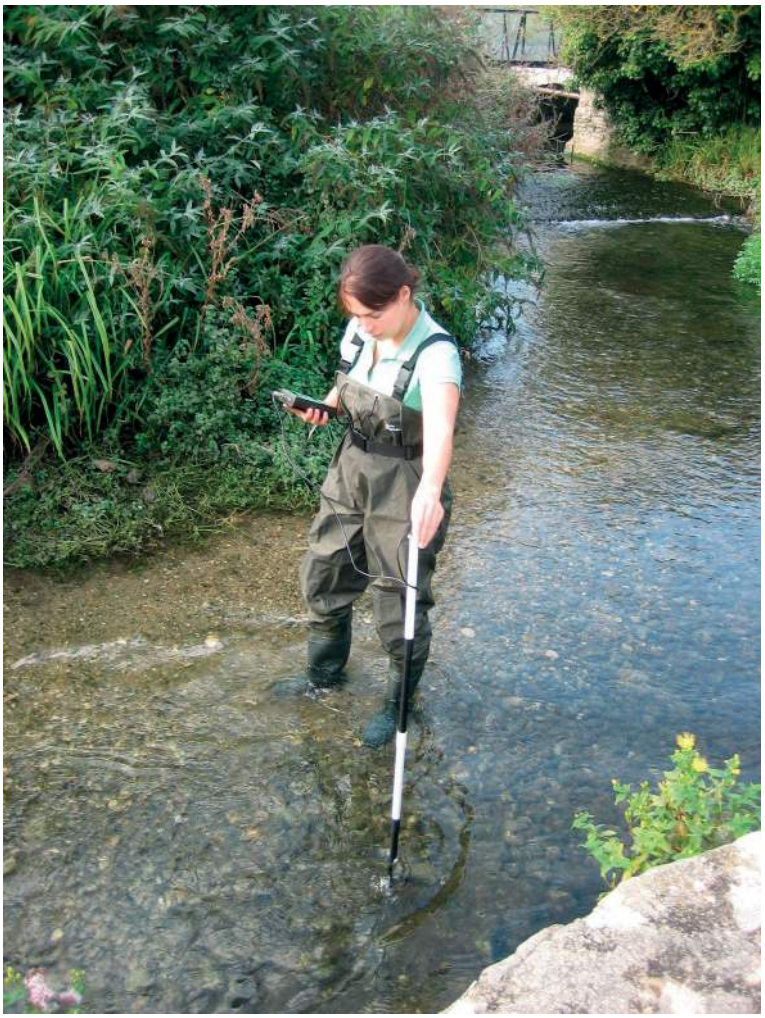

https://xtremepape.rs/

Table 1 for Question 7

Results of velocity measurements for method 2 (using velocity meter)

Group A

Speed of flow (m per sec)				
Site	Right side of channel	Centre of channel	Left side of channel	Average
1	0.5	0.8	0.6	0.6
2	0.8	1.2	0.9	0.9
3	1.1	1.3	1.0	**1.1**
4	1.5	1.9	1.4	**1.6**

Group B

Speed of flow (m per sec)				
Site	Right side of channel	Centre of channel	Left side of channel	Average
1	0.6	0.9	0.7	0.7
2	0.6	1.0	0.8	0.8
3	1.1	1.4	1.1	1.2
4	1.6	2.0	1.5	1.7

Site 1 is furthest upstream and site 4 is furthest downstream

Fig. 12 for Question 7

Ruler

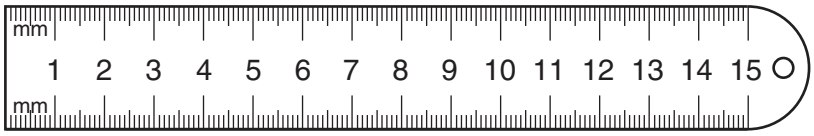

Roundness score chart

Shape	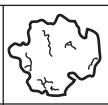	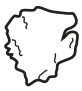	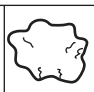	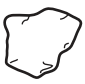	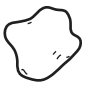	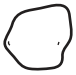
Score	1	2	3	4	5	6
Description	very angular	angular	a little angular	a little rounded	rounded	very rounded

https://xtremepape.rs/

Table 2 for Question 7

Bedload measurements

Group A

Site	Average length of long axis (cm)	Average roundness score
1	5.0	4.5
2	7.4	4.6
3	9.7	3.6
4	9.3	4.3

Group B

Site	Average length of long axis (cm)	Average roundness score
1	7.2	3.4
2	10.8	3.7
3	**15.4**	**3.9**
4	9.8	3.0

Site 1 is furthest upstream and site 4 is furthest downstream

Fig. 14 for Question 8

Resident questionnaire

I am doing this questionnaire as part of my Geography coursework. Please will you answer the following questions?

1. How many years have you lived in the village?

.....

2. Where did you live before moving to the village?

.....

3. What is the main reason you live in the village?

.....

Thank you

© UCLES 2014

https://xtremepape.rs/

BLANK PAGE

https://xtremepape.rs/

BLANK PAGE

© UCLES 2014

https://xtremepape.rs/

BLANK PAGE

Copyright Acknowledgements:

Question 4 Photograph A Jane Stephens © UCLES

Permission to reproduce items where third-party owned material protected by copyright is included has been sought and cleared where possible. Every reasonable effort has been made by the publisher (UCLES) to trace copyright holders, but if any items requiring clearance have unwittingly been included, the publisher will be pleased to make amends at the earliest possible opportunity.

Cambridge International Examinations is part of the Cambridge Assessment Group. Cambridge Assessment is the brand name of University of Cambridge Local Examinations Syndicate (UCLES), which is itself a department of the University of Cambridge.

© UCLES 2014

https://xtremepape.rs/